Read the pictures

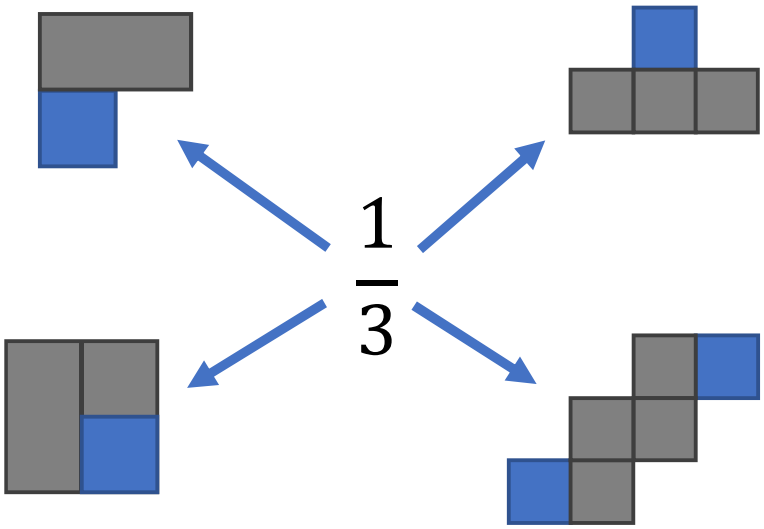

Which shapes are one-third blue?

Read the pictures

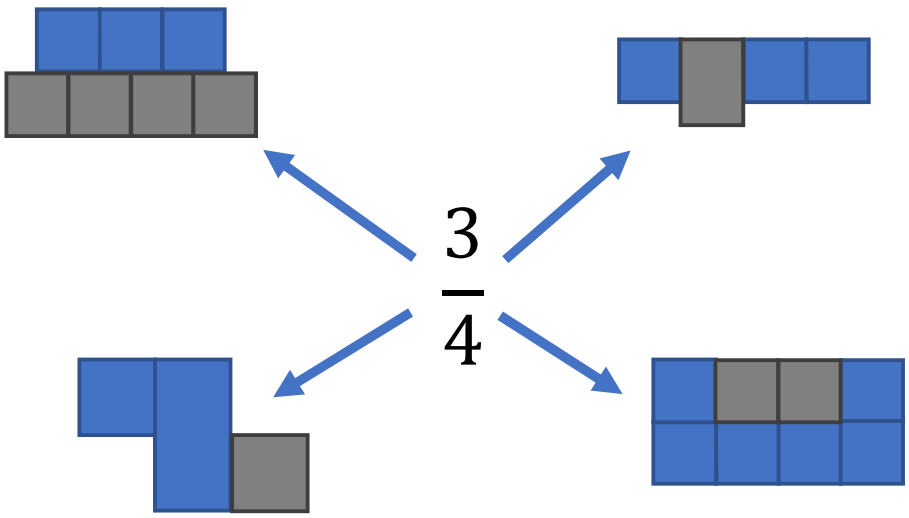

Which shapes are three-quarters blue?

Read the picture

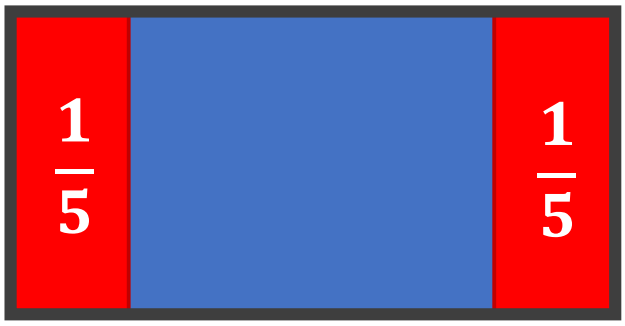

What fraction of the shape is red?
What fraction of the shape is blue?

red =

blue =

Draw

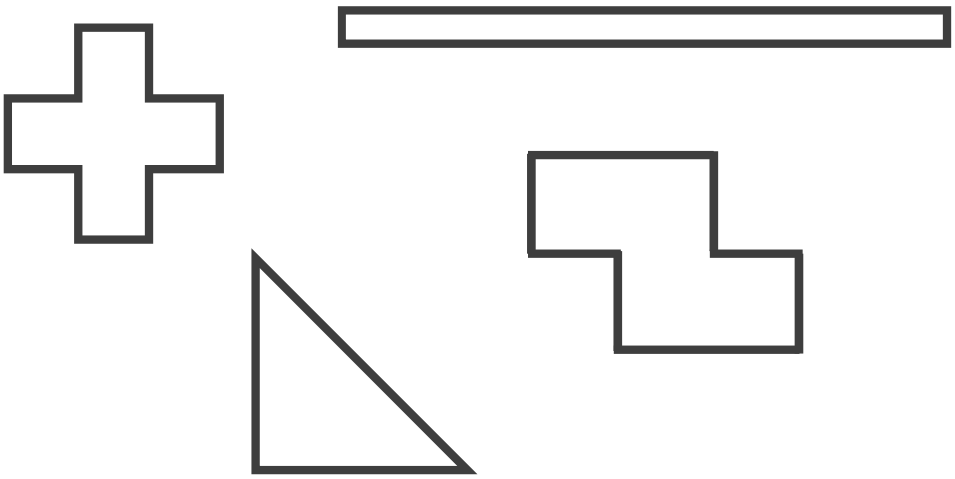

Shade in $\frac{1}{4}$ of each shape: