Statistics

A

Name _____

1

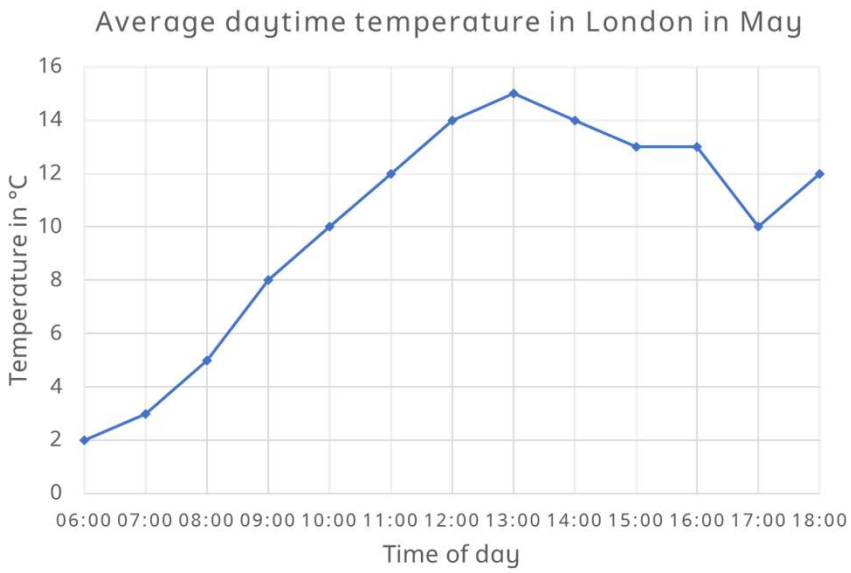

The line graph shows the average temperature in London.

At what time was the temperature the highest?

_____ 1 mark

At what times of day was the temperature 10 °C?

_____ _____ 2 marks

What was the temperature at 4 o'clock in the afternoon?

_____ 1 mark

How many degrees warmer was it at 4 pm than 9 am?

_____ 2 marks

2

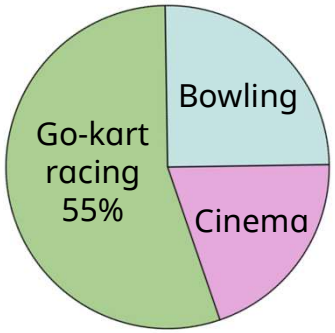

20 children were asked where they would like to go on a trip.
The results are shown in the pie chart below.

What percentage of children chose bowling?

_____ 1 mark

What percentage of children chose the cinema?

_____ 2 marks

How many children chose go-karting?

_____ 2 marks

White Rose Maths

3

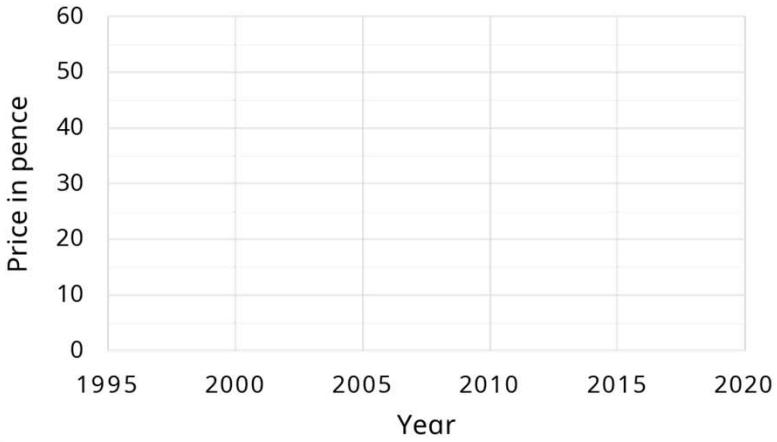

The table shows the change in the price of a chocolate bar since 1995

Year	1995	2000	2005	2010	2015	2020
Price (p)	15	20	30	30	45	60

Draw a line graph to show this information.

2 marks

4 Eva records how many glasses of water she drinks each day.

Mon	Tues	Wed	Thur	Fri	Sat	Sun
8	9	7	6	9	10	7

What is the mean number of glasses she drinks?

_____

1 mark

The following week, the mean number of glasses is 10. How many more glasses of water did Eva drink in this week?

_____

2 marks

5

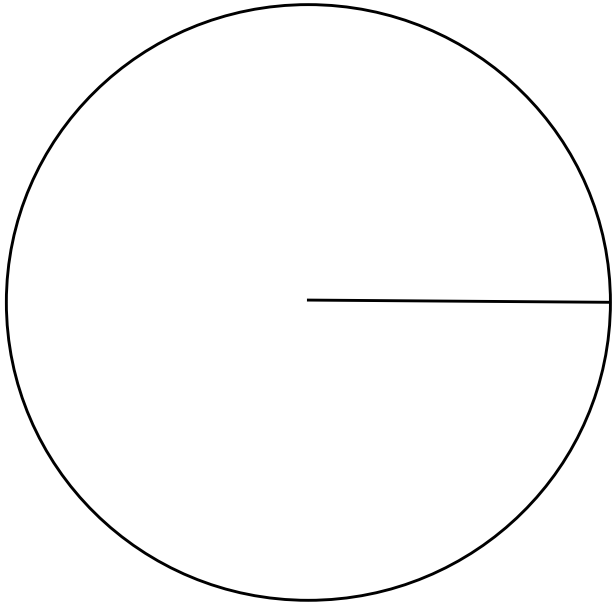

60 people were asked to choose their own pizza topping.
Complete the table.

Pizza topping	Number of people	Degrees
Vegetable	12	72
Cheese	9	
Pepperoni	18	108
Other	21	126
Total	60	

2 marks

Show the results in the pie chart.

2 marks

White Rose Maths